Best suited to 2nd Grade

PLACE VALUE Task Cards: EXPANDED FORM

Numbers to 1000

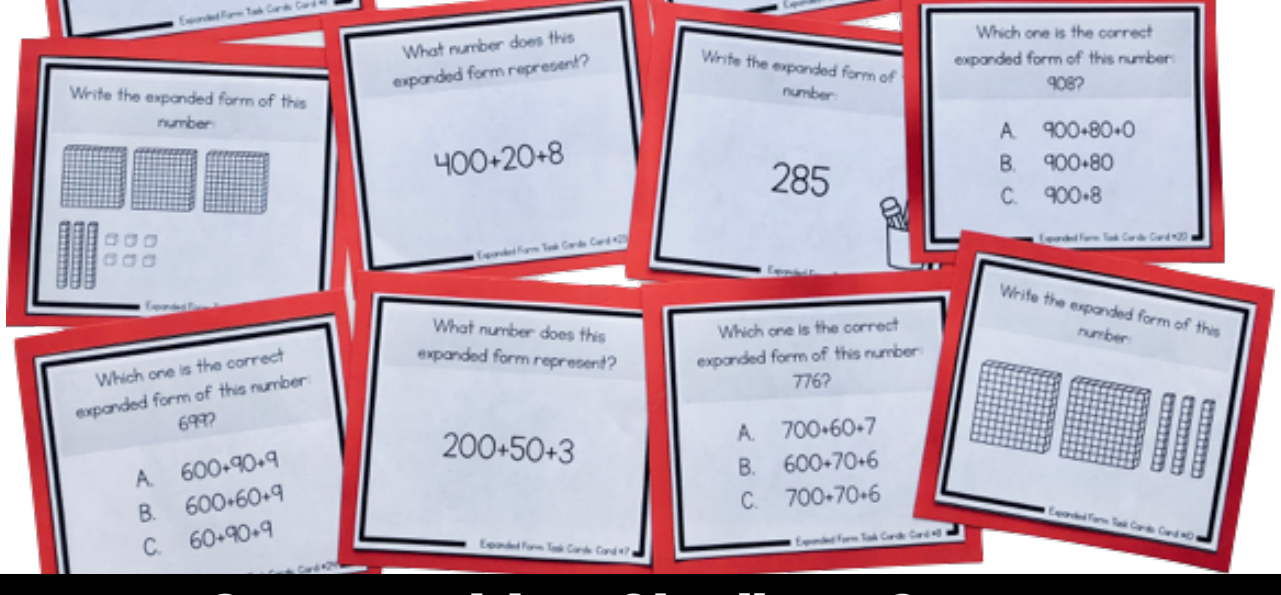

Created by Shelley Gray

About this Resource

This resource includes 24 task cards to reinforce expanded form. This skill will be reinforced in a variety of ways, such as expanding a number, looking at expanded form and identifying the number, and writing expanded form from a base 10 representation. The 24 task cards use numbers to 1000.

If your curriculum expects students to work with numbers to 1200, I have included 6 bonus task cards that you can use. You'll find them near the end of this file.

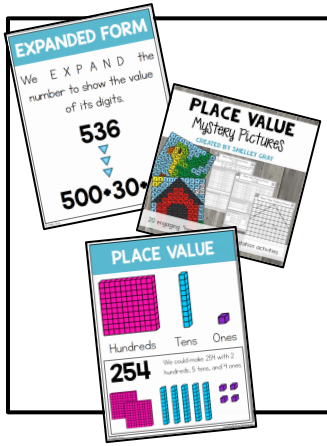

Ready to REALLY tackle place value this year? See all place value resources here:

https://www.teacherspayteachers.com/Store/Shelley-Gray/Category/Place-Value-333183

I'd love to help you get really strategic with your math instruction this year! Join me over on my website, ShelleyGrayTeaching.com for ideas, tips, and resources!

http://shelleygrayteaching.com/

This resource includes...

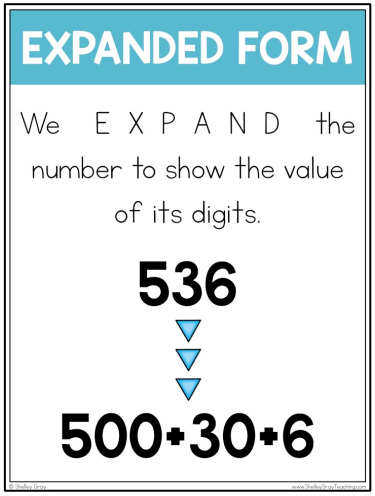

A classroom poster for easy reference

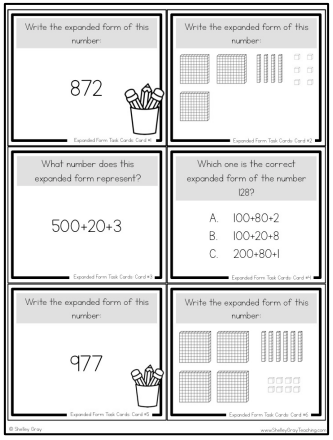

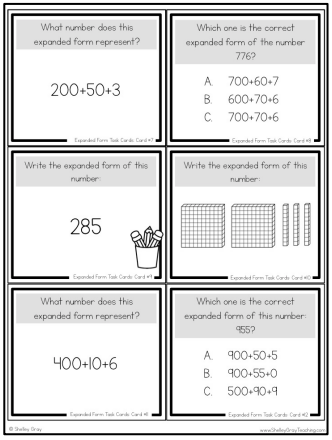

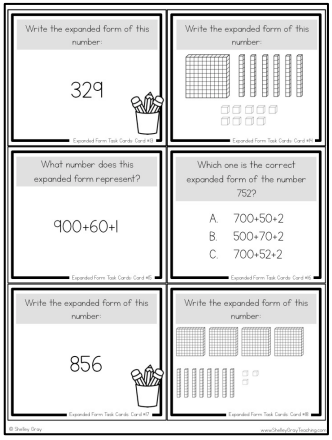

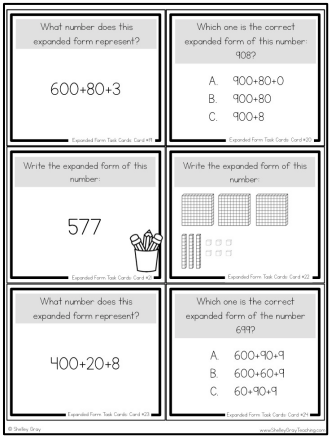

Twenty-four task cards to practice expanded form in a variety of different ways:

Recording sheets to help students stay organized:

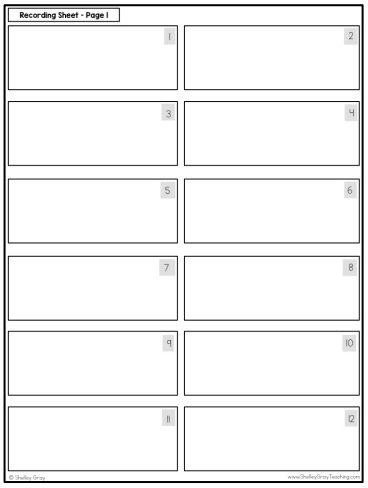

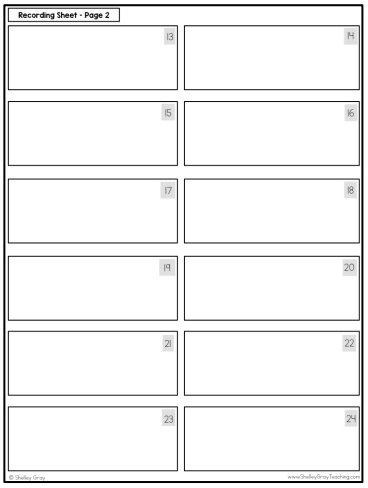

Recording Sheet - Page 1

1	2
3	4
5	6
7	8
9	10
11	12

© Shelley Gray www.ShelleyGrayTeaching.com

Recording Sheet - Page 2

13	14
15	16
17	18
19	20
21	22
23	24

© Shelley Gray www.ShelleyGrayTeaching.com

Answer keys to make self-checking a breeze!

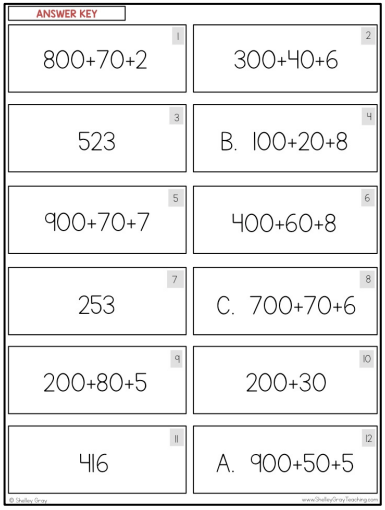
ANSWER KEY

1 800+70+2	2 300+40+6
3 523	4 B. 100+20+8
5 900+70+7	6 400+60+8
7 253	8 C. 700+70+6
9 200+80+5	10 200+30
11 416	12 A. 900+50+5

© Shelley Gray www.ShelleyGrayTeaching.com

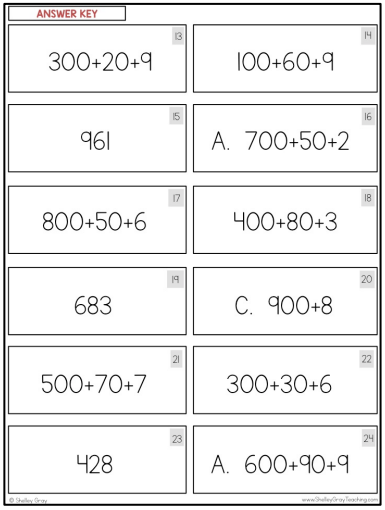
ANSWER KEY

13 300+20+9	14 100+60+9
15 961	16 A. 700+50+2
17 800+50+6	18 400+80+3
19 683	20 C. 900+8
21 500+70+7	22 300+30+6
23 428	24 A. 600+90+9

© Shelley Gray www.ShelleyGrayTeaching.com

PLUS!

6 bonus task cards for curriculum that works with numbers to 1200!

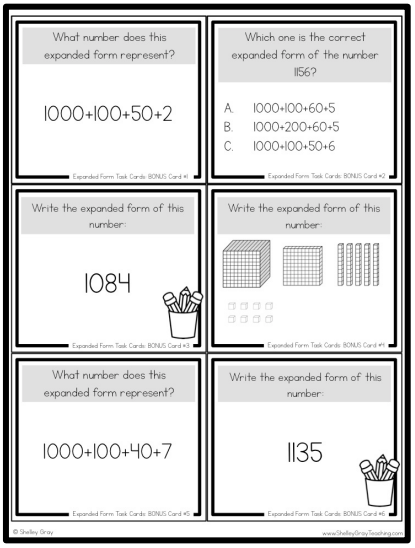
What number does this expanded form represent?

1000+100+50+2

Expanded Form Task Cards: BONUS Card #1

Which one is the correct expanded form of the number 1156?

A. 1000+100+60+5
B. 1000+200+60+5
C. 1000+100+50+6

Expanded Form Task Cards: BONUS Card #2

Write the expanded form of this number:

1084

Expanded Form Task Cards: BONUS Card #3

Write the expanded form of this number:

Expanded Form Task Cards: BONUS Card #4

What number does this expanded form represent?

1000+100+40+7

Expanded Form Task Cards: BONUS Card #5

Write the expanded form of this number:

1135

Expanded Form Task Cards: BONUS Card #6

© Shelley Gray www.ShelleyGrayTeaching.com

www.ShelleyGrayTeaching.com