DECIMAL ACTIVITIES

Tenths and Hundredths

SHELLEY GRAY

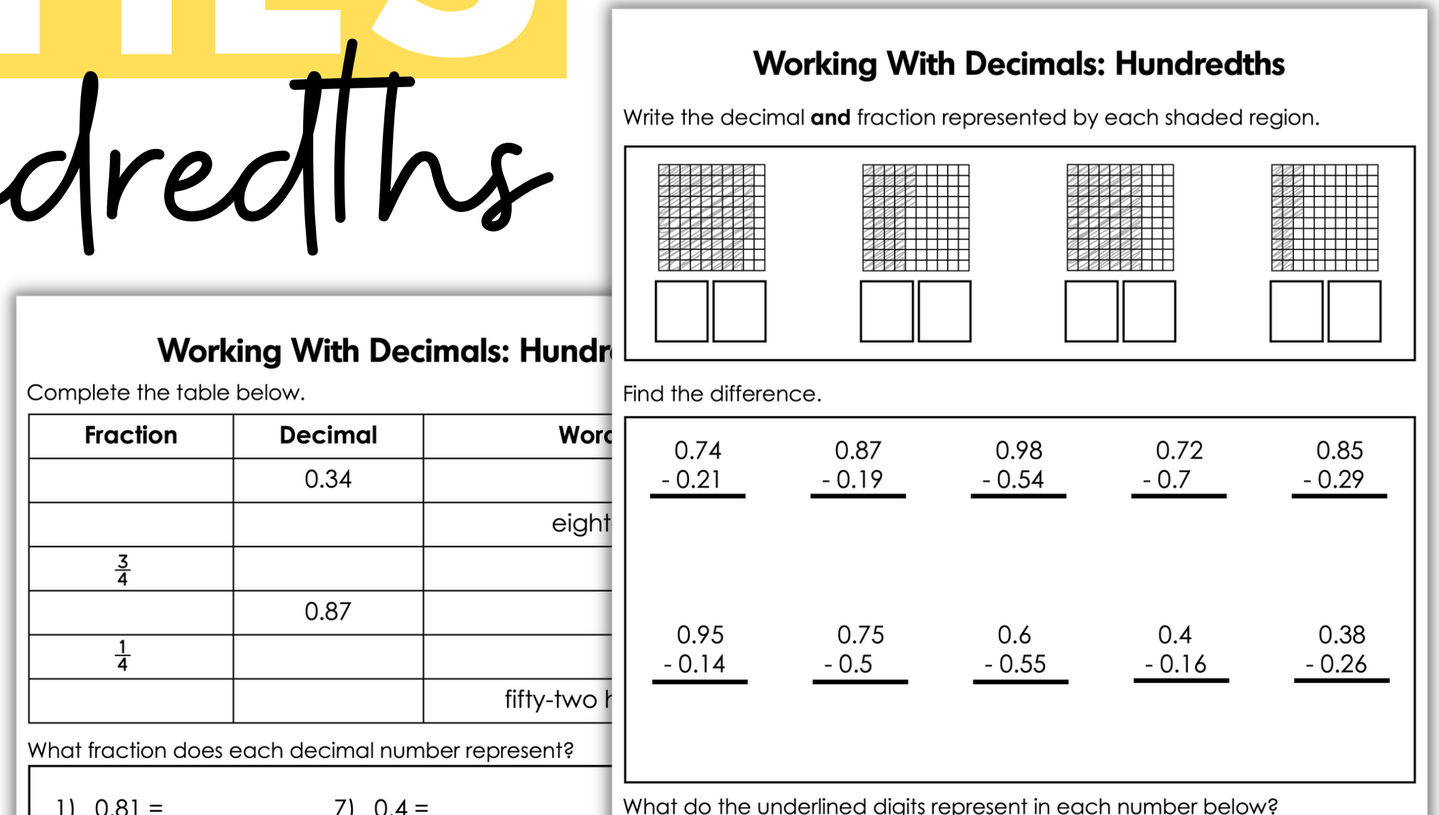

Working With Decimals: Hundr

Complete the table below.

Fraction	Decimal	Word
	0.34	
		eight
$\frac{3}{4}$		
	0.87	
$\frac{1}{4}$		
		fifty-two h

What fraction does each decimal number represent?

1) 0.81 =

7) 0.4 =

Working With Decimals: Hundredths

Write the decimal **and** fraction represented by each shaded region.

Find the difference.

0.74 - 0.21	0.87 - 0.19	0.98 - 0.54	0.72 - 0.7	0.85 - 0.29
0.95 - 0.14	0.75 - 0.5	0.6 - 0.55	0.4 - 0.16	0.38 - 0.26

What do the underlined digits represent in each number below?

Looking for a variety of

engaging

activities for decimal numbers?

Luckily, learning about decimals doesn't have to be boring! Take a look at the **huge variety** of fun decimal activities that are included in this bundle!

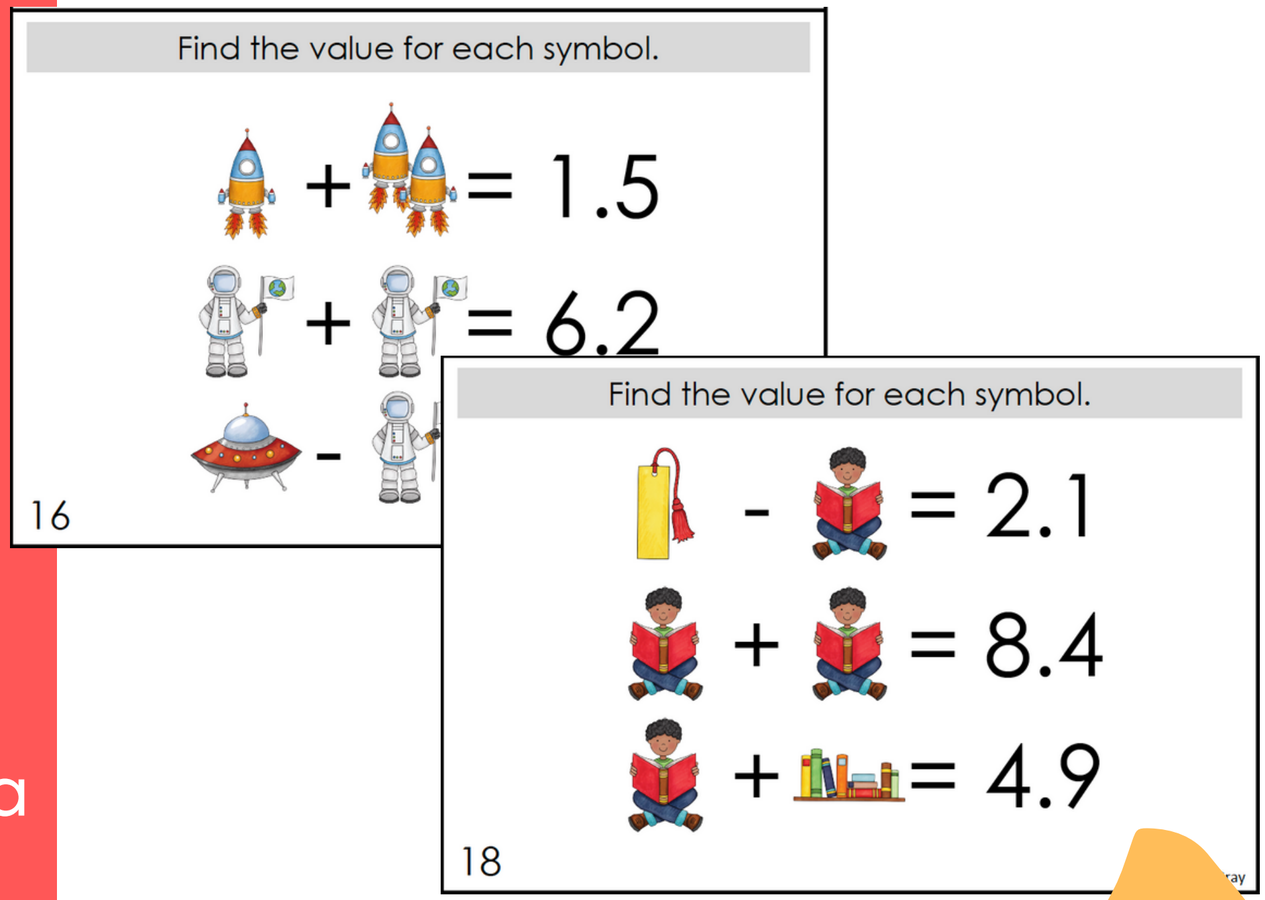

Logic Puzzles to incorporate critical and algebraic thinking! Your students will love this challenge!

MYSTERY NUMBER #1

USE THE CLUES TO ELIMINATE NUMBERS.

Clue #1: I have an odd digit and an even digit.

Clue #2: The digit in my tenths place is less than the digit in my hundredths place.

Clue #3: I am between zero and one-half.

Clue #4: My tenths digit is a factor of 8.

Clue #5: I am worth one quarte

Use the X to eliminate the numbers.

0.56	0.81
0.23	0.26

MYSTERY NUMBER #3

Use the clues to eliminate numbers:

Clue #1: I have two digits after my decimal.

Clue #2: I am more than 0.1 but less than 0.4.

Clue #3: Both of my digits are odd numbers.

Clue #4: The digit in my tenths place is closer to 0 than my other digit.

Clue #5: I am closer to 0.2 than I am to 0.3.

0.25	0.55	0.35	0.16	0.45
0.22	0.19	0.11		0.14

Mystery numbers to reinforce decimal vocabulary and place value concepts

DECIMALS

Find the difference.

0.9 - 0.4

8

© Shelley Gray

Task cards for tenths and hundredths

DECIMALS

d the sum.

0.73

+ 0.26

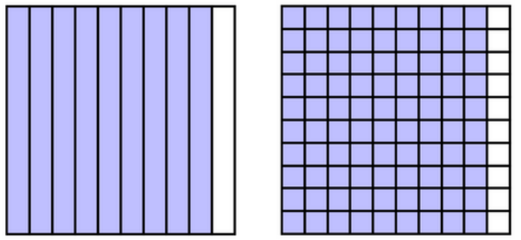

How are these models the same? How are they different?

© Shelley Gray

DECIMALS

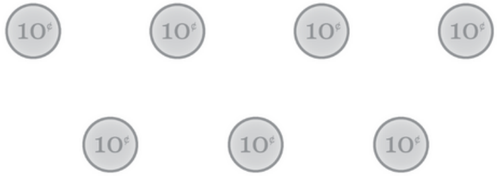

Which decimal number do these coins represent?

17

© Shelley Gray

A wide variety of worksheets for tenths and hundredths

Working With Decimals: Hundredths

Fill in the blanks.

1) 3 tenths and 4 hundredths = _____ hundredths
2) ___ tenths and ___ hundredths = 47 hundredths
3) 2 tenths = _____ hundredths
4) ___ tenths = 60 hundredths
5) 5 tenths and 1 hundredth = _____ hundredths
6) ___ tenths and ___ hundredths = 96 h
7) 8 tenths and 3 hundredths = _____ hu

Convert the hundredths to tenths.

Hundredths → Tenths

1) 0.90 = _____
2) 0.70 = _____
3) 0.50 = _____

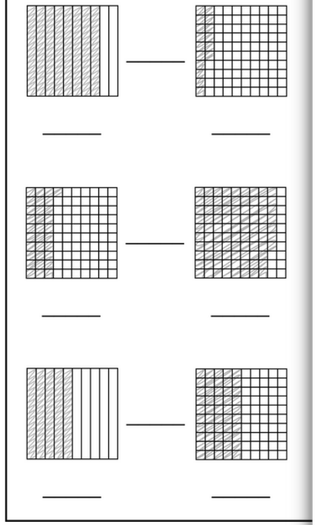

Represent each model with a decimal

© Shelley Gray

Working With Decimals: Hundredths

Underline the decimal numbers that are less than $\frac{3}{4}$.

0.63 0.11 0.25 0.77
0.7 0.48 0.32
0.96 0 0.84 0.5

Circle the decimal numbers that are greater than $\frac{1}{4}$.

0.67 0.18 0.2 0.73
1.0 0.49 0.31

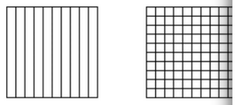

Show four-tenths on the mode

Four-tenths is equivalent to _____ hur

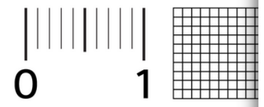

Show six-tenths on the models

Six-tenths is equivalent to _____ hund

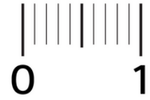

Show eight-tenths on each of

Eight-tenths is equivalent to _____

© Shelley Gray

Working With Decimals: H

Complete the table below.

Fraction	Decimal	
	0.34	
$\frac{3}{4}$		
	0.87	
$\frac{1}{4}$		
		fifty

What fraction does each decimal number represe

1) 0.81 = _____
2) 0.24 = _____
3) 0.49 = _____
4) 0.2 = _____
5) 0.32 = _____
6) 0.8 = _____
7) 0.4 = _____
8) 0.7 = _____
9) 0.26 = _____
10) 0.19 = _____
11) 0.75 = _____
12) 0.96 = _____

Order the decimals.

Least to Greatest	Greatest to Least
0.15, 0.1, 0.94 _____	0.86, 0.16, 0.6 _____
0.73, 0.81, 0.48 _____	0.77, 0.19, 0.9 _____
0.5, 0.62, 0.14 _____	0.18, 0.96, 0.36 _____

Working With Decimals: Hundredths

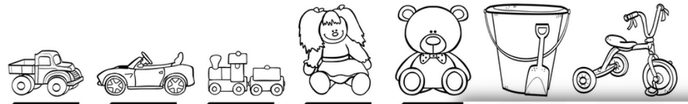

Use the price list to solve each problem.

$2.59 $1.53 $2.65 $4.36 $3.74

Annette has $5.00. What are two possible toy combinations your work.

Karen has $4.00. Which toy could she purchase that would g of change?

Morgan has $9. If he buys two tricycles, how much money w

How much more is the teddy bear than the shovel and buck

Order the costs of the toys from most expensive to least exp

© Shelley Gray

Decimal Addition and Subtraction Kaleidoscope

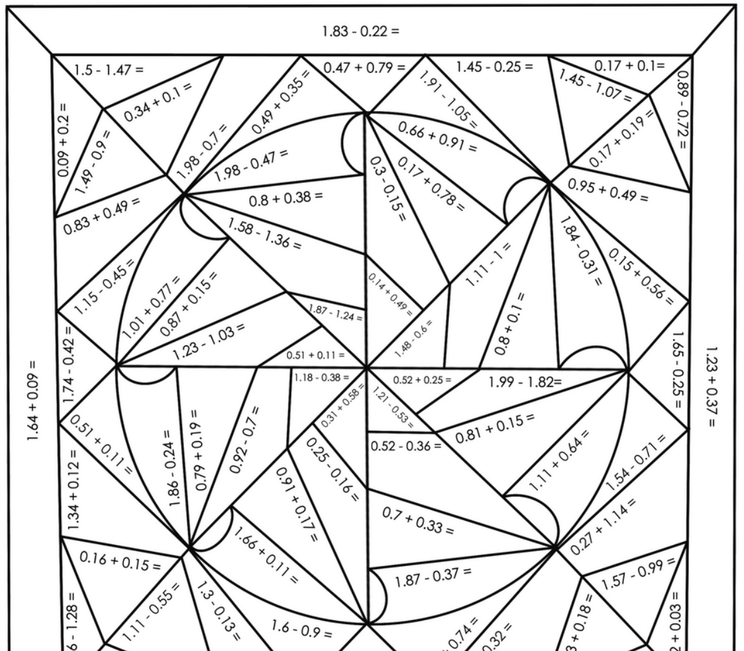

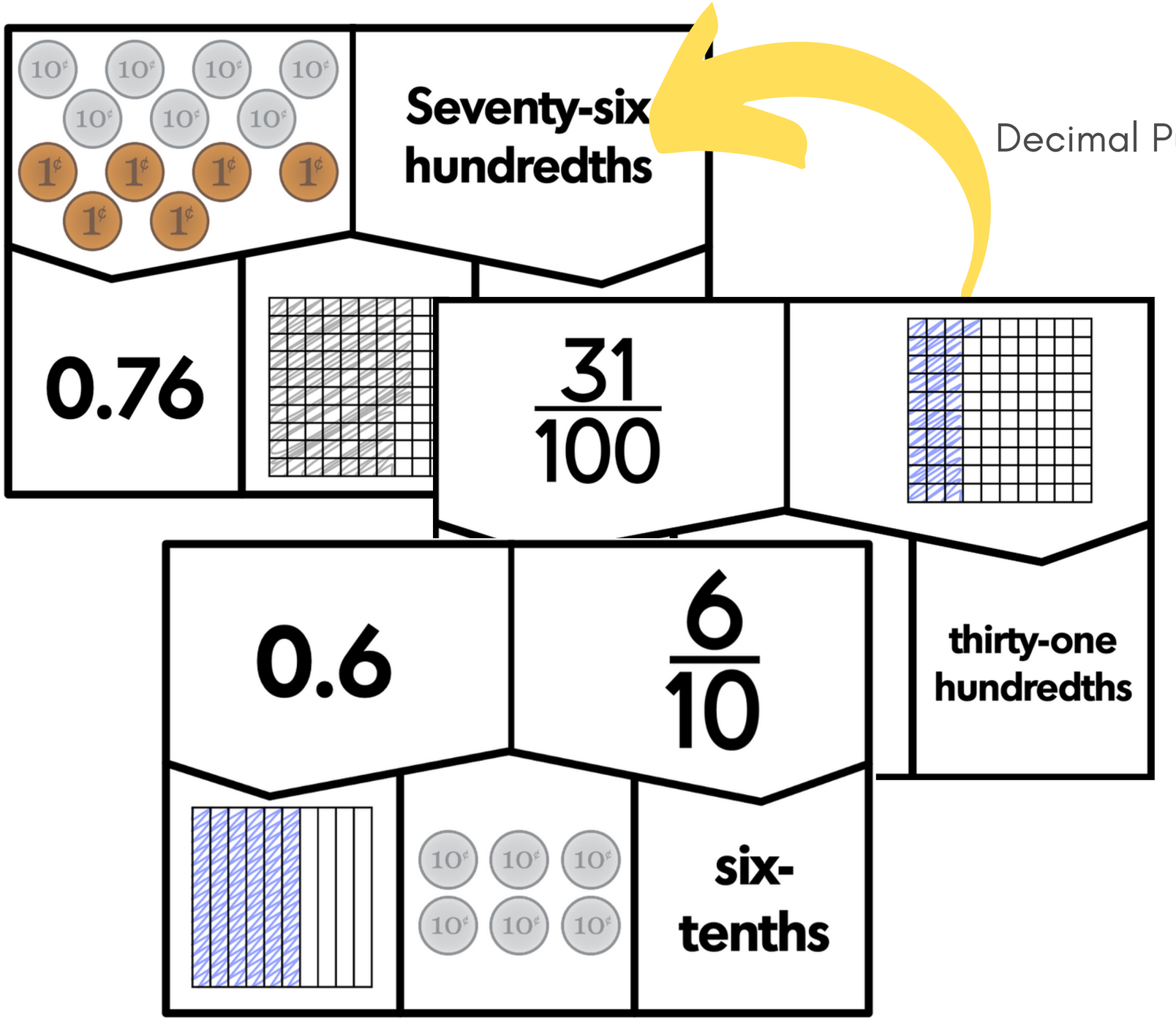

Solve each equation and shade according to the key.

Red 0 - 0.29	**Orange** 0.3 - 0.59	**Yellow** 0.6 – 0.89
Green 0.9 – 1.19	**Blue** 1.2 – 1.49	**Purple** 1.5 – 1.79

Decimal Puzzles

and more!