


CHRISTMAS


IDENTIFYING FRACTIONS

What fraction is **shaded**?



ONE

What fraction is **shaded**?



TWENTY-TWO

What fraction is **unshaded**?



FOUR

24
TASK
CARDS

Ready to add some


low-prep

activities to your math centers
this December?

Simply laminate the task cards
and make copies of the
recording sheets for your
students!




What fraction is **unshaded**?



NI

A task card featuring five candy canes. Three are fully colored with red, white, and green stripes, while two are unshaded (white with black outlines). The question asks for the fraction of unshaded canes.


What fraction is **unshaded**?



NI

A task card featuring a 3x4 grid of gingerbread men. The top two rows consist of eight brown (shaded) gingerbread men. The bottom row consists of three brown gingerbread men and one white (unshaded) gingerbread man. The question asks for the fraction of unshaded gingerbread men.

What fraction is **shaded**?




TWENTY-ONE

A task card featuring a 3x3 grid of Christmas ornaments. The top two rows consist of six green (shaded) ornaments. The bottom row consists of three white (unshaded) ornaments. The question asks for the fraction of shaded ornaments.

Simple,
visual
representations

What fraction is **shaded**?



ONE

A task card featuring four light bulbs. Three are yellow (shaded) and one is white (unshaded). The question asks for the fraction of shaded light bulbs.

This set includes
24 task cards

to practice working with identifying fractions.

Task cards include fractions to twelfths. Students will write the fractions in both numerical form and word form.


A recording sheet is included to help students stay organized.


CHRISTMAS FRACTIONS RECORDING SHEET


Write each fraction in numerical form and word form.

Task Card #	Numerical Form	Word Form	Task Card #	Numerical Form	Word Form
1.			13.		
2.			14.		
3.			15.		
4.			16.		
5.			17.		
6.			18.		
7.			19.		
8.			20.		
9.			21.		
10.			22.		
11.			23.		
12.			24.		

© Shelley Gray www.ShelleyGrayTeaching.com

What fraction is shaded?


What fraction is shaded?


What fraction is shaded?


TWENTY-TWO

FOUR

Ideas for Use



Morning Tubs



Math Centers



Early Finisher Activity

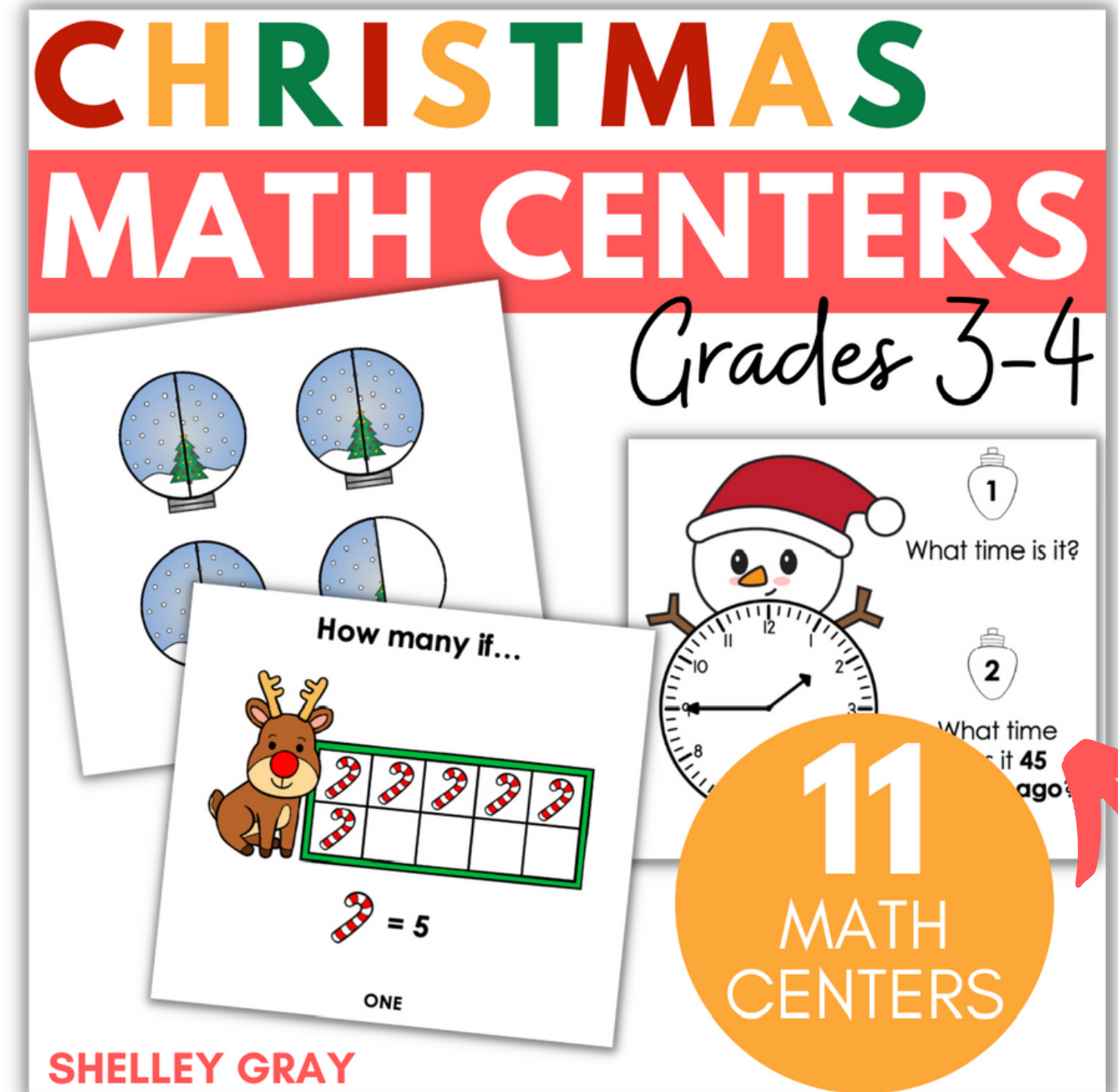


Around the Room Gallery Walk

Tip:

Let your students work in partners and listen to the amazing math conversation that occurs!

Or, if you'd like a variety of math center activities like this one, check out the **Christmas Math Center Bundle.**



See the Christmas Math Center Bundle **HERE.**