FOURTH GRADE

ADDITION WITH SUMS TO 10,000 Task Cards

Fill in the blanks. +5000=6548 9260+=9860 +546=3546	Solve the problem. Hadley jumps 123 times and Ember jumps 98 times. How many times did they jump altogether? Addition with Sume to 10,000 Task Cards Cards Cards 201	Write the number that is: 700 more than 195	Use left-to-right addition to solve: 4358+1232= 376+321= 58+43= Addition with Sume to 0.000 Task Cards Card +3
Write an equation that equals each shaded number. 1 2 3 4 6 7 8 9 0 1 2 3 4 5 7 8 9 0 1 2 1 4 5 7 8 9 0 1 1 1 1 1 6 7 8 9 0 1 1 1 1 1 6 7 8 9 0 <td< td=""><td></td><td>Number 10 more 50 more 100 more 387 </td><td>Circle the facts that have a sum greater than 5000. 4355+2000 4000+765 254+300 459+1000 4090+1020 78+45</td></td<>		Number 10 more 50 more 100 more 387	Circle the facts that have a sum greater than 5000. 4355+2000 4000+765 254+300 459+1000 4090+1020 78+45


Created by Shelley Gray

About this Resource

This resource includes 24 task cards to reinforce addition with sums to 10,000. Students will use these task cards to practice this concept in a variety of different ways, including missing addends, true/false, number lines, problem-solving, and more.

For more information on effective strategies for addition that will take your teaching to the next level, please refer to this post on my website:

www.ShelleyGrayTeaching.com/effective-strategies-for-teaching-addition-facts



Are you looking for even more support with teaching addition strategies in your classroom? The Addition Station will transform your teaching, allowing your students to master addition facts and strategies at their own pace. Find the Addition Station here:

https://www.teacherspayteachers.com/Product/The-Addition-Station-First-Grade-1781284




I'd love to help you get really strategic with your math instruction this year! Join me over on my website, ShelleyGrayTeaching.com for ideas, tips, and resources!

http://shelleygrayteaching.com/

This resource includes...

Twenty-four task cards to practice addition with sums to 10,000 in a variety of different ways:





Fill in the blanks.	Circle the facts that have a sum greater than 5000.		
+400=1560 1000+=6767 +10=9093 xates, use Surs, 6, 0000 Tail Surs, 5, 0107	4355+2000 4000+765 254+300 459+1000 4090+1020 78+15 Addstaret State & 0.1000 Table Cards (ard 9)		
Solve the problem. Every day, 1200 letters pass through the mail-com Bull foday, there were 300 more than usual How many letters were there today?	Fill in the number chart. Number 9 more 8 more 7 more 128 2 2 2 2 2317 2 2 2 2 556 2 2 2 2 2		
Show how you could <u>break up the</u> <u>second number</u> to solve this equation SH429 + 544 Autoriak Ser & 1000 1at Cast Gard	Use left-to-right addition to solve 87+23= 1276+1343= 279+234= Autor at loss 6000 tac det certe		


equations that are true.	Solve the problem.		
2389-1000-3389 76-35+11 398-126-101 26-231-369 314-6-200-3715 877-3000-3877 A85-5-21 5-22 5000 38 54-54	Chester rides 1000 meters on his sociater, and then another 546 meters. How many meters ald Chester ride in all?		
Solve:	Fill in the missing numbers:		
649+12= 5478+4000= 324+1000= Although Says by 5000 that Gards Card of	+4000=4552 2000+=4300 +1000=1029		
Write the number that is:	Fill in the number chart.		
300 more than 5664: 	Number 00 More 1000 More 65		



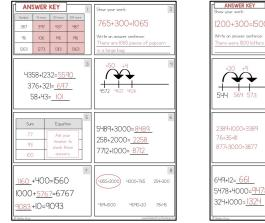
Recording sheets to keep students organized.







Answer keys to make self-checking a breeze!



ANSWER KET						
Show your work:	9	Number	9 more	8 more	7 more	10
1200+300=1500		128	137	136	135	
Write an answer sentence:		2317	2326	2325	2324	
There were 1500 letters today.	_	556	565	564	563	
+20 +9	П					12
			87+23	3= <u>110</u>	_	
+	-1	2	76+13	-13= <u>2</u> 6	519	
544 564 573		2	79+23	34= <u>51(</u>	3	
	13	Show you	r work:			H
2389+1000=3389 76+35=III		1000	+546	=1546		
877+3000=3877		Write an Chester			in al	
				o manere	a a contra	_
649+12= <mark>661</mark>	15	552	+400	0=45	52	16
5478+4000= 9478						
		2000				
324+1000= <u>1324</u>		<u> 29</u>	+1000)=102	9	
States Dray				2000	Bhelley(Gray Teac	hingcon

d				_
ANSWER KEY	Number	100 More	1000 More	18
FRAN	65	165	1065	
5964	1092	1192	2092	
	442	542	1442	
Show your work: 19				20
157+24=181 Write an answer sentence: Altogether there were 181 people at the store over the two days.	9260+	5000=6 <u>600</u> =98 546=354	360	
560+300=860 2 1300+1300=2600 650+400=1050 225+2000=2225 2	+200		+ ^q + 7/0	22
2654		=221 swer sentence they jumpe		24

www.ShelleyGrayTeaching.com