DECIMAL NUMBERS WITHIN 10

LOGIC PROBLEMS

Find the value for each symbol.






$$= 4.2$$



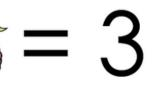


Find the value for each symbol.



$$-6 = 6$$







= 7.4

GRADE 4-C

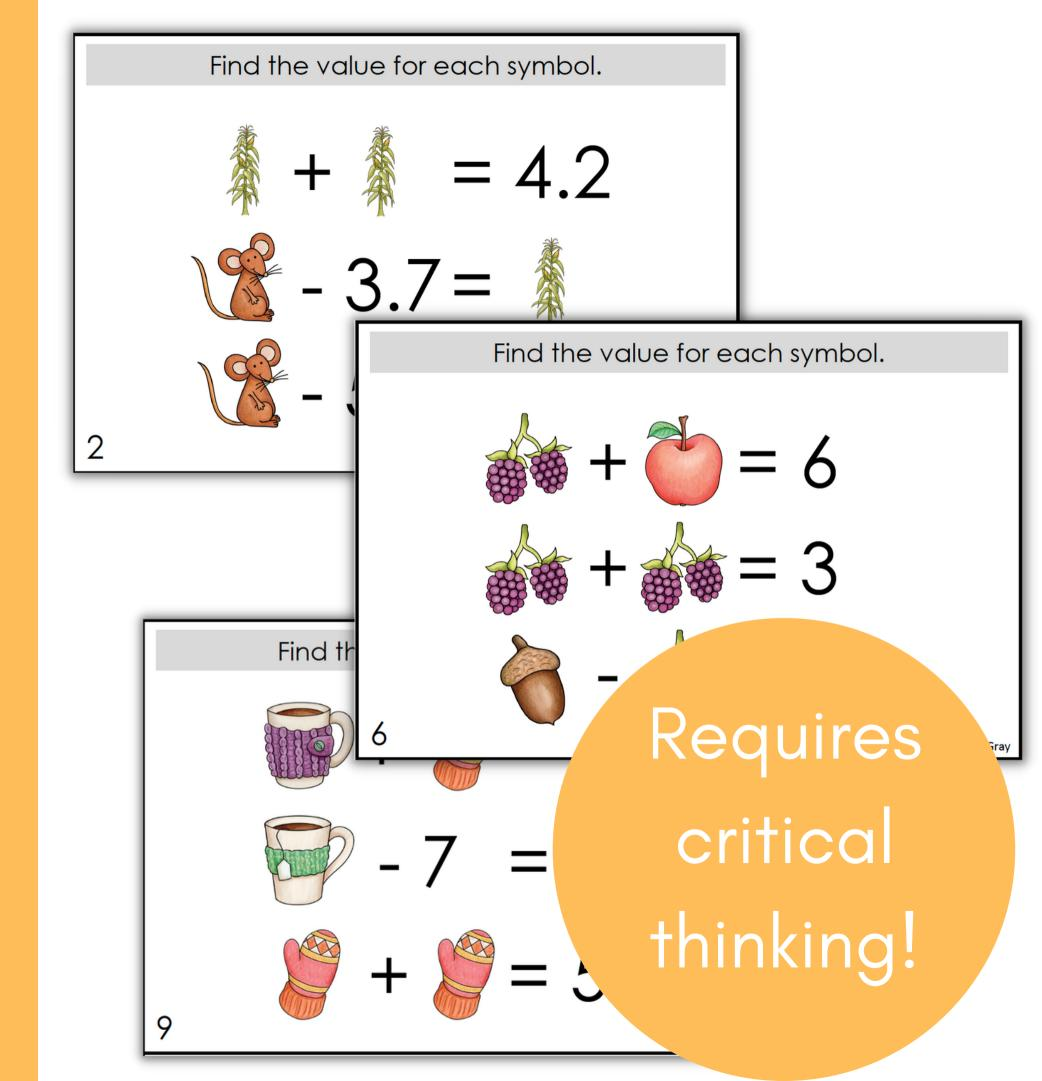
SHELLEY GRAY

Ready to challenge

your students in a new way?

These Logic Puzzles will require your students to use algebraic thinking, providing a whole new element of challenge!





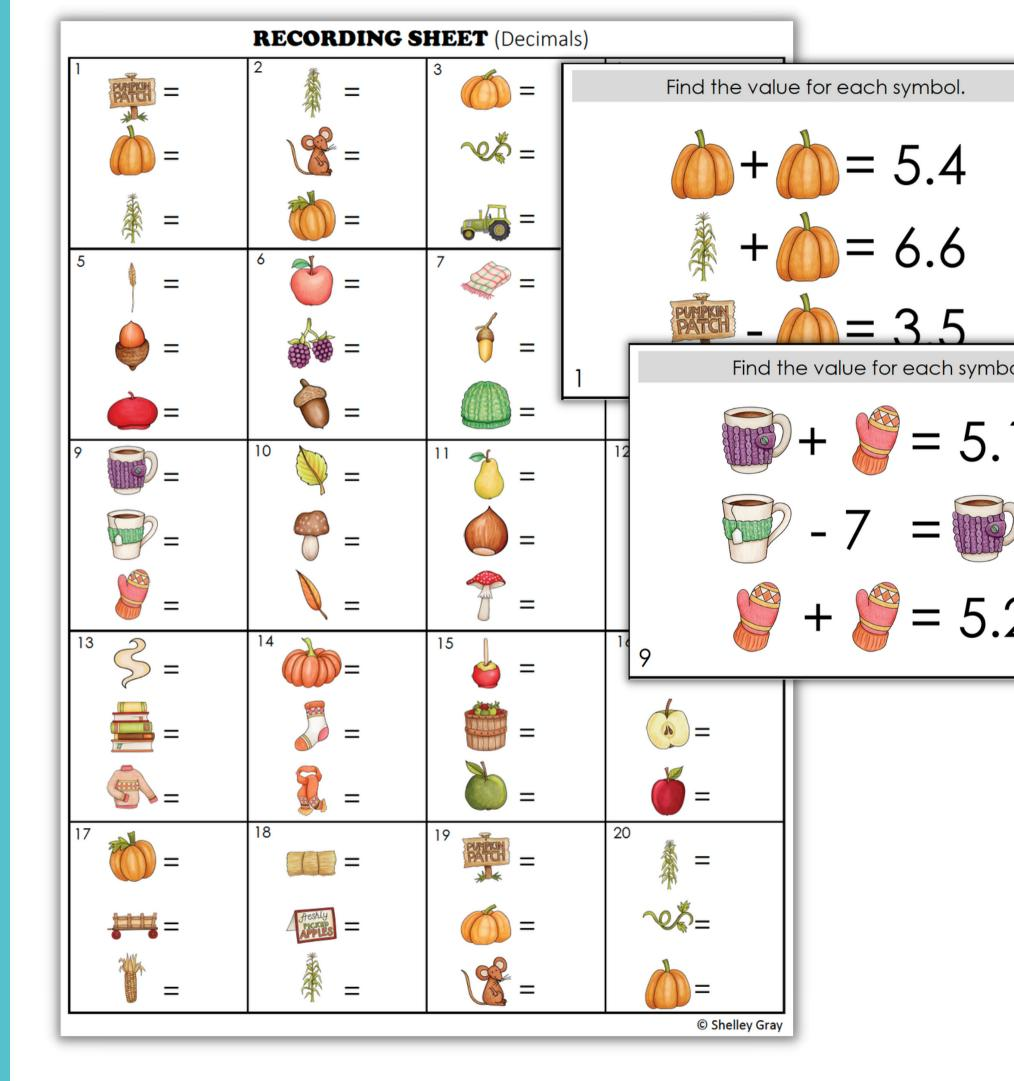
This set includes

20 logic puzzles

that focus on addition and subtraction of decimal numbers within 10.

But don't be fooled! These puzzles are trickier than they look!

A recording sheet is included to make student organization simple.



deas for Use



Morning Tubs



Math Centers



Early Finisher Activity



Around the Room Gallery Walk

Tip:


Let your students work in partners and listen to the amazing math conversation that occurs!

Looking for a bigger bundle of puzzles?

Try using differentiated puzzles to provide a "just right" challenge for <u>all</u> your students.

This bundle includes 160 logic puzzles at 8 different levels!

Try letting students chose the set that challenges them perfectly to increase their metacognition and encourage them to take responsibility for their own learning!



Differentiate to all your students with the Fall Logic Puzzle Bundle HERE.